ST. THOMAS KINDERGARTEN, SAHIBABAD
ENGLISH WORKSHEET 1
CLASS – NURSERY

D/P

Worksheets are attached here. You are requested to use one English (4 lines) notebook for helping your child to complete the given worksheets.

Name- _____ Section- ___

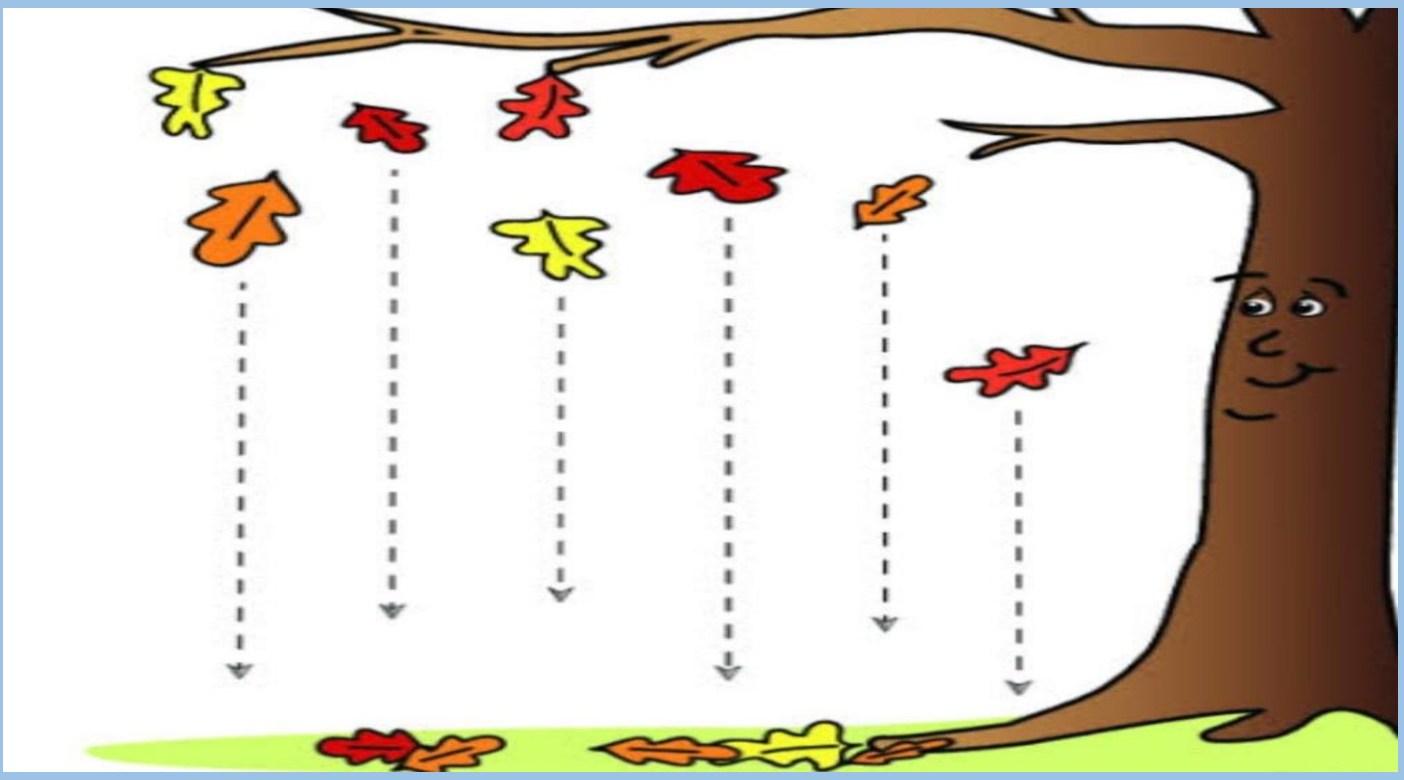

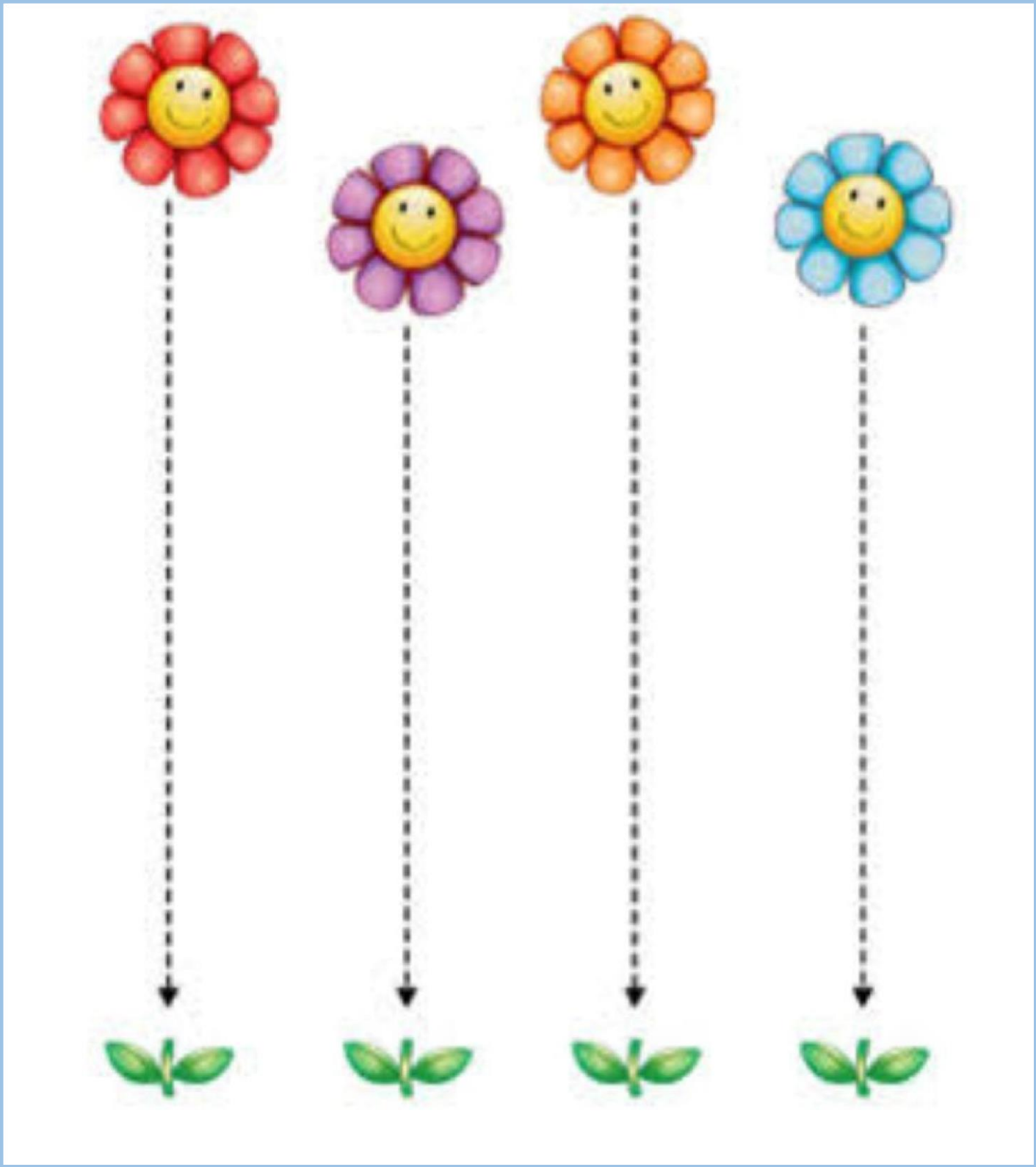

Instructions:- Let us learn to make standing lines. Write one page standing lines in your English notebook.

WORKSHEET 2

Name-_____ Section-___

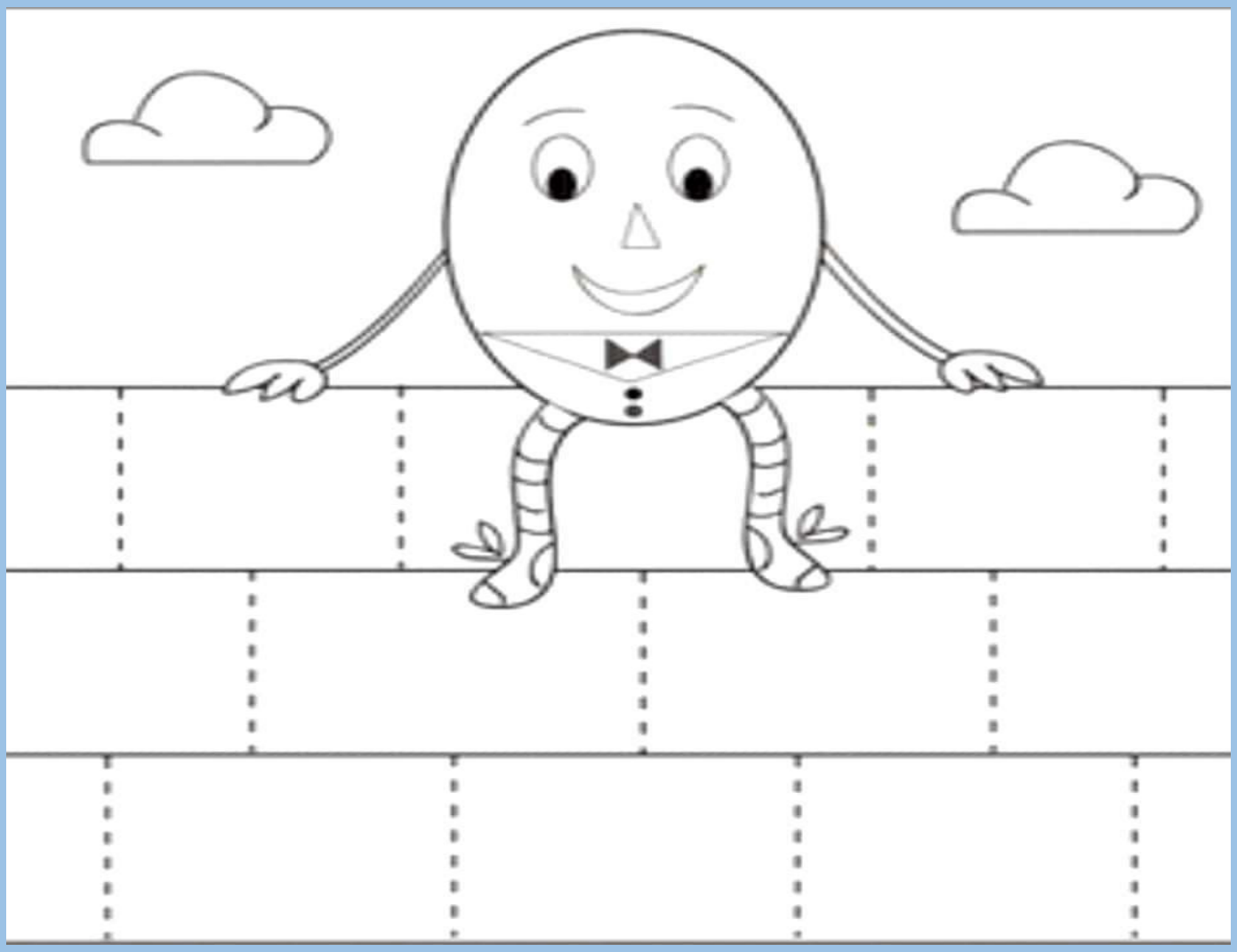

Instructions:- Look at the pattern below and write one page standing lines in English notebook.

ST. THOMAS KINDERGARTEN, SAHIBABAD

E.V.S. WORKSHEET 1

CLASS – NURSERY

Name- _____ **Section- ___**

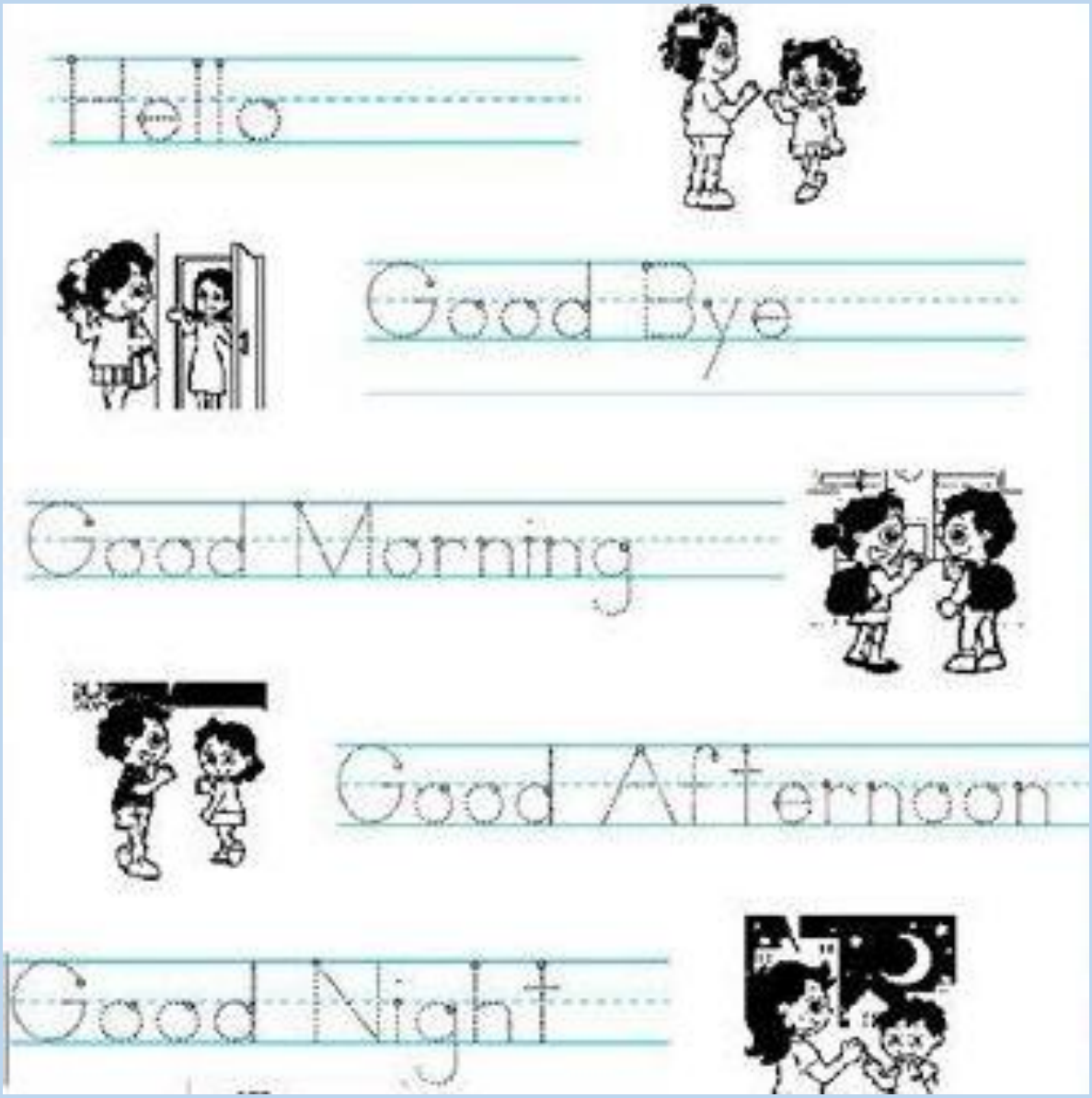

Let us learn some words which are useful in greeting someone. Make sure you use these words often.

ST. THOMAS KINDERGARTEN, SAHIBABAD
MATHS WORKSHEET 1
CLASS – NURSERY

D/P

Worksheets are attached here. You are requested to use one maths (small square box) notebook for helping your child to complete the given worksheets.

Name- _____ Section- ___

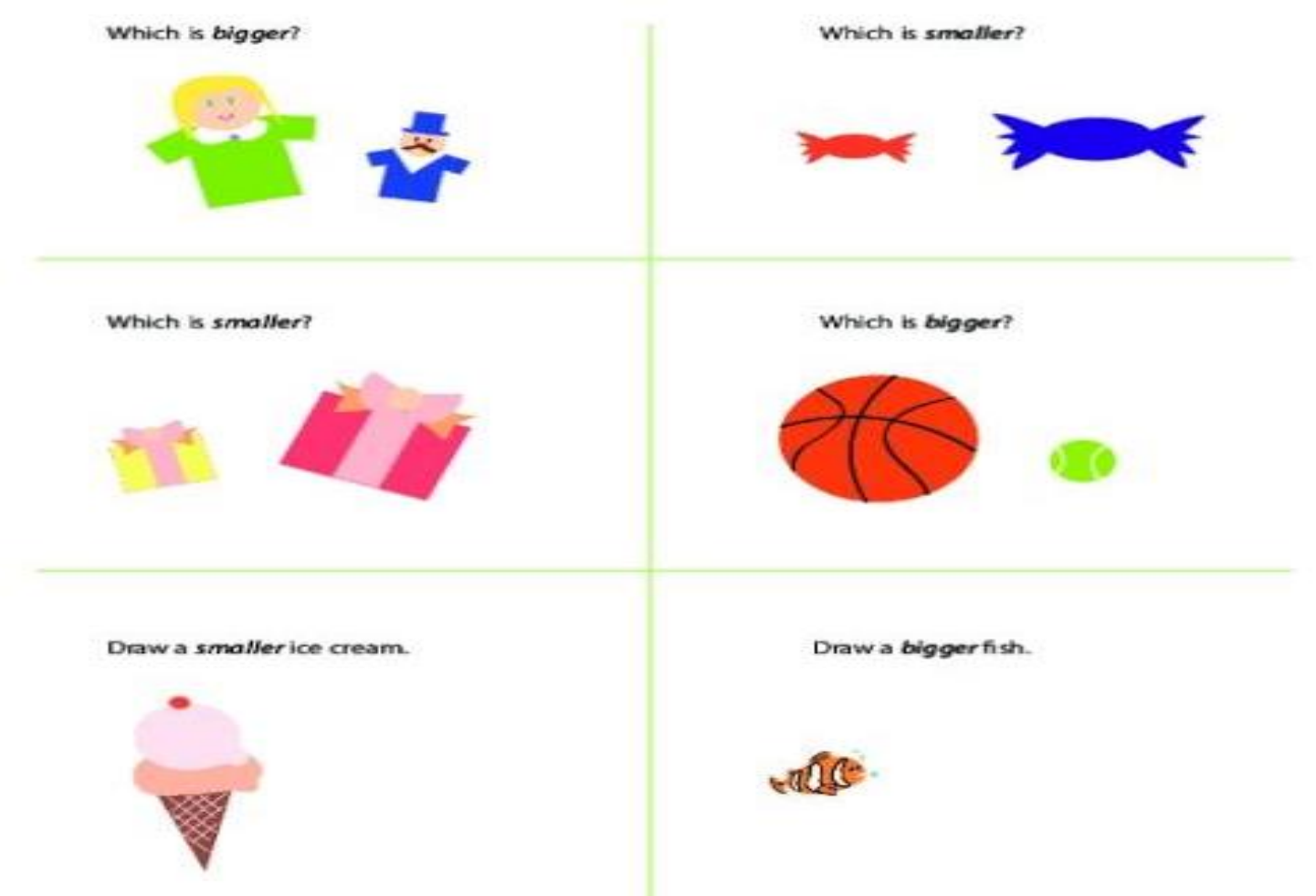

Instructions: - Parents may draw the below given pictures in the notebook and help the child to learn the concept. Look at the pictures and answer the following questions by circling the correct picture. All the maths worksheets are to be done in your maths notebook.

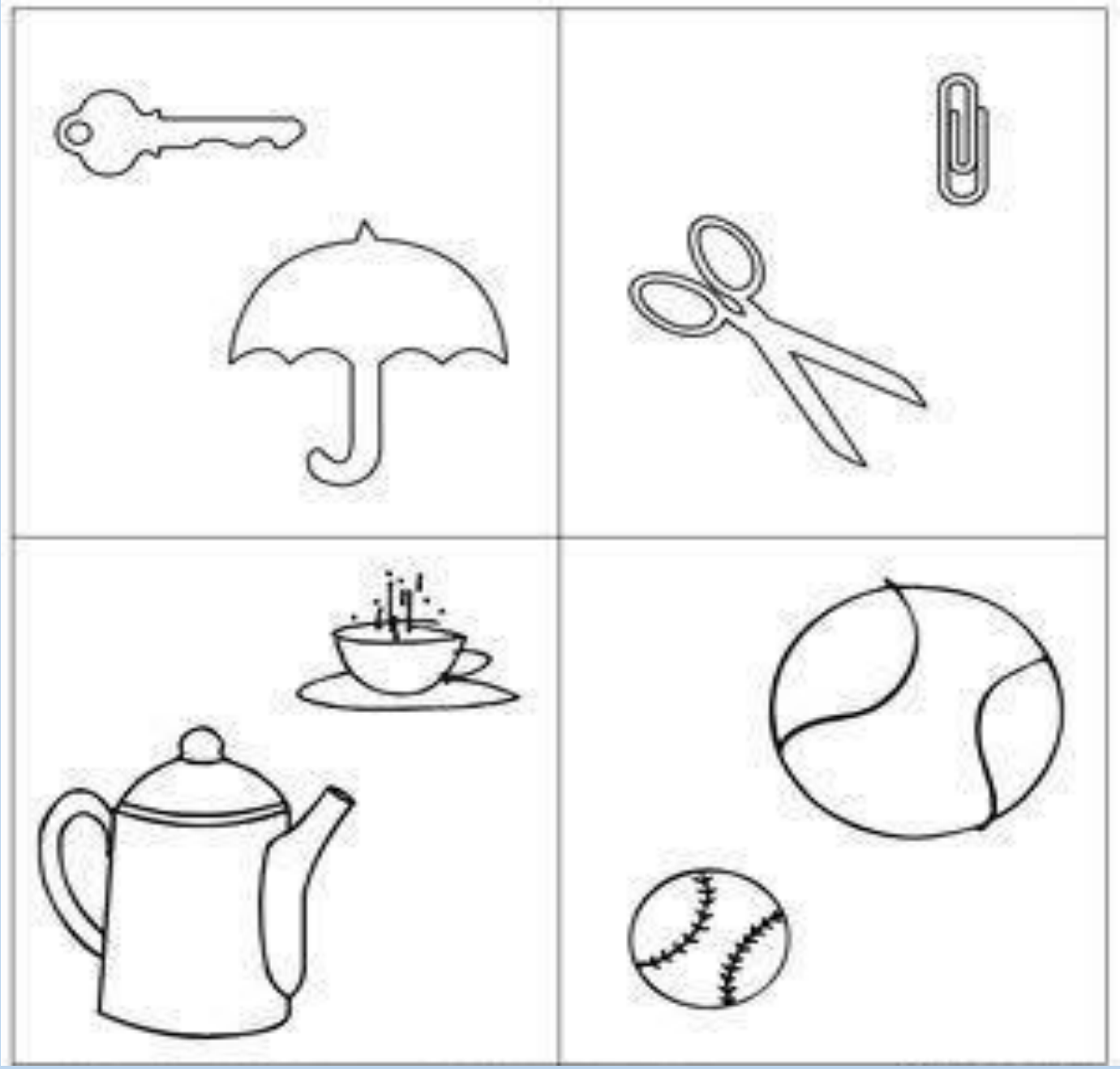

Instructions: - Look at the objects in each of the four sections. Colour the big object in red and the small object in orange.

Q1.

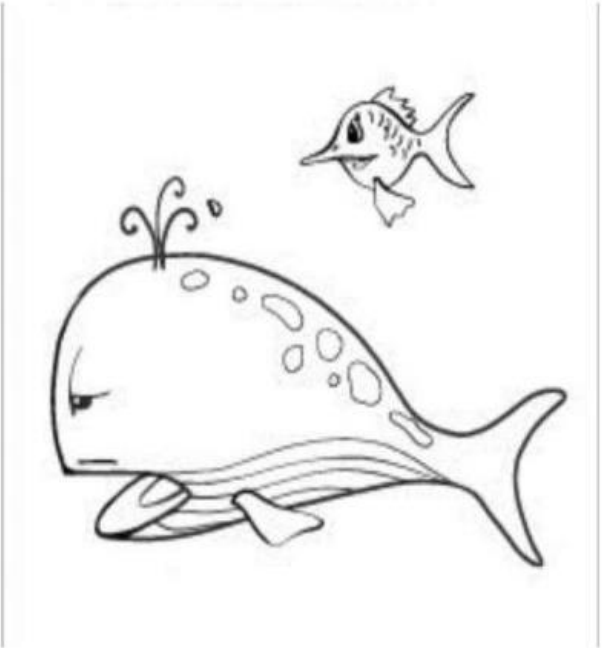

Colour the animal which is big ?

Q2.

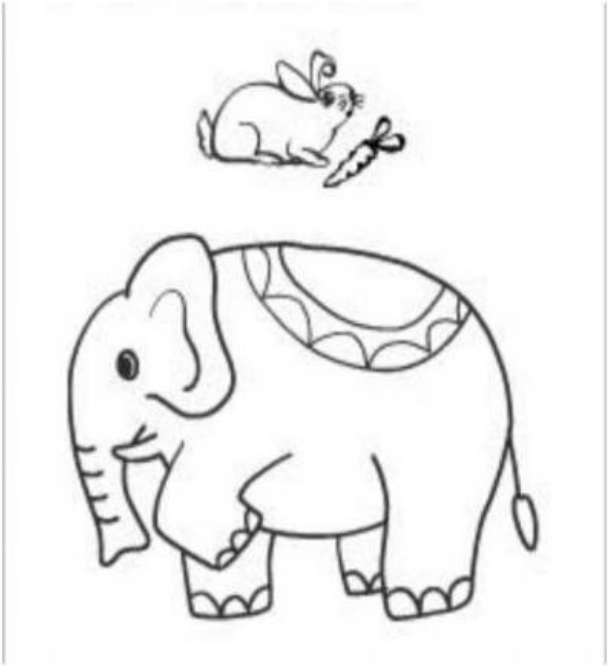

Colour the animal which is small ?

WORKSHEET 2

Name- _____ Section- ___

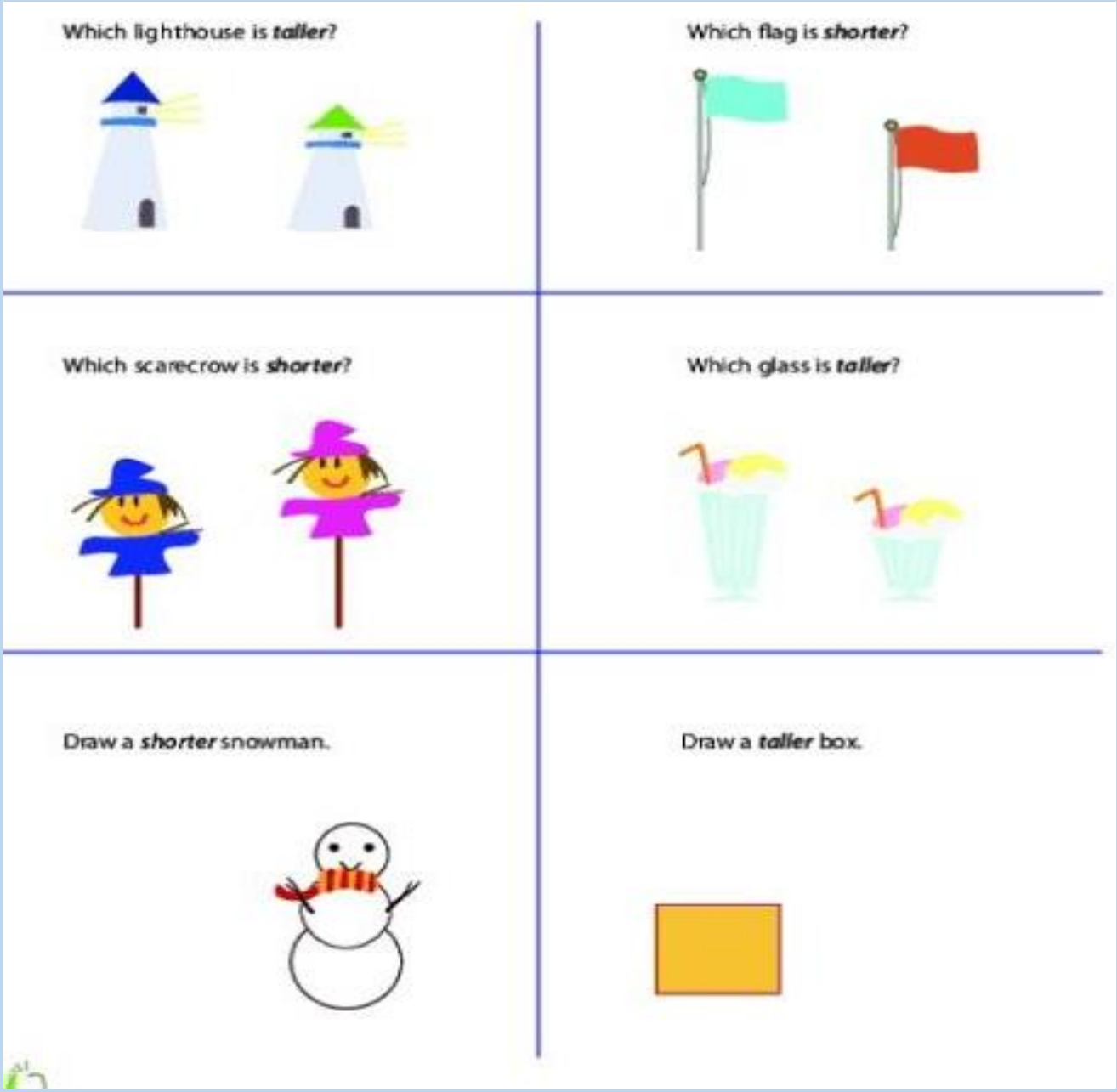

Instructions:- Parents may draw the below given pictures in the notebook and help the child to learn the concept. Look at the pictures below and answer the questions by circling the correct picture.

Instructions:- Look at the pictures in the boxes. Answer the questions by circling the correct picture.

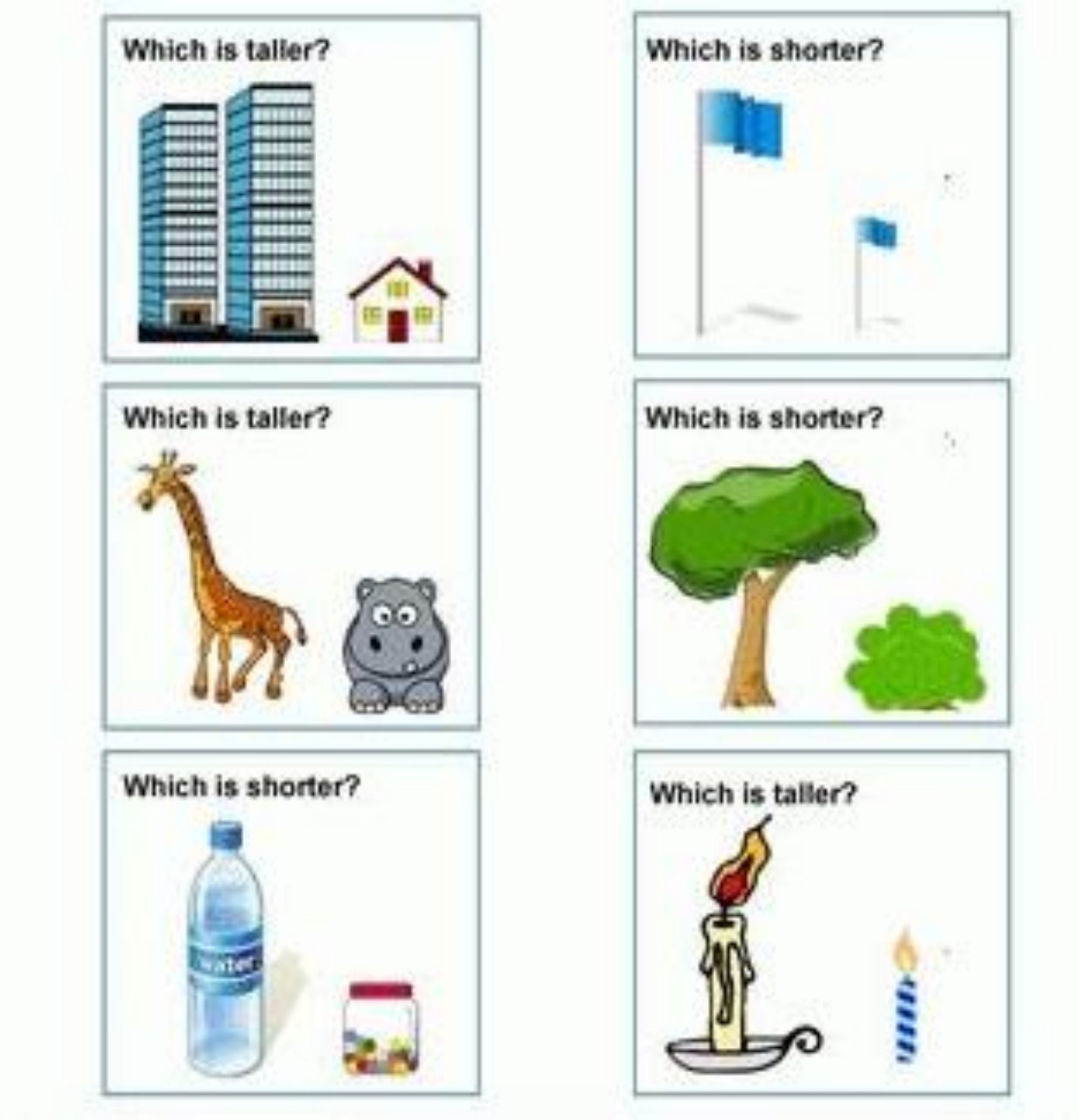

Circle the taller picture:-

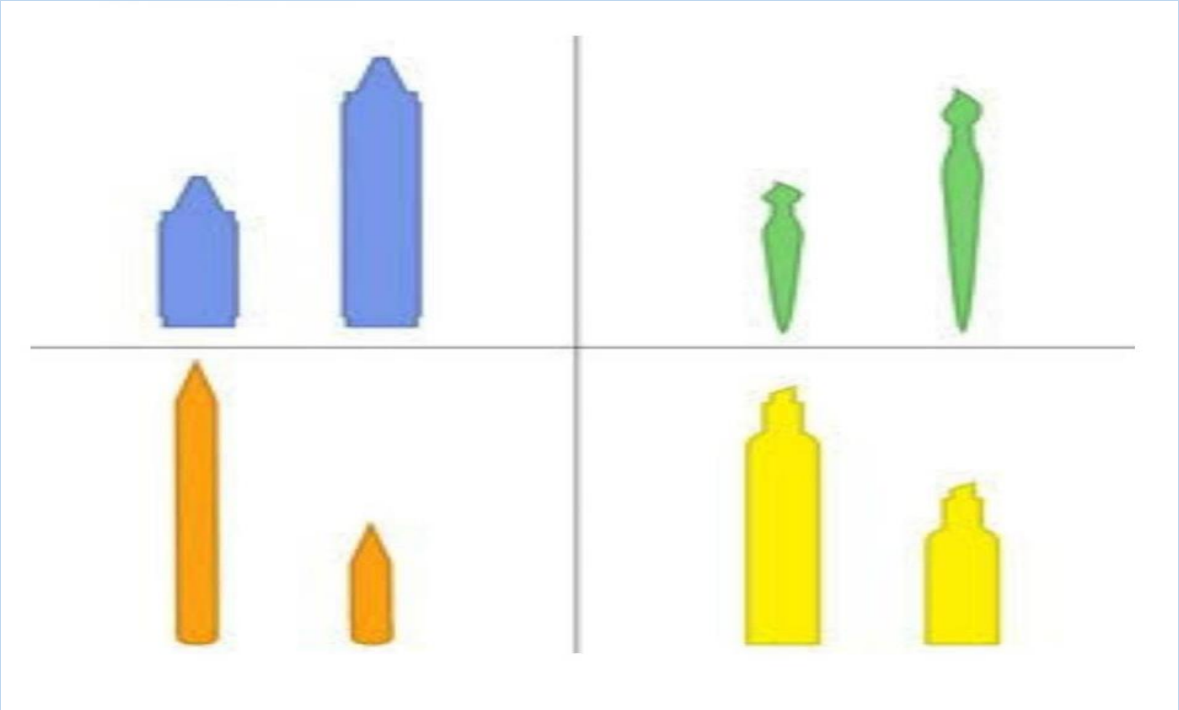

Circle the shorter picture:-

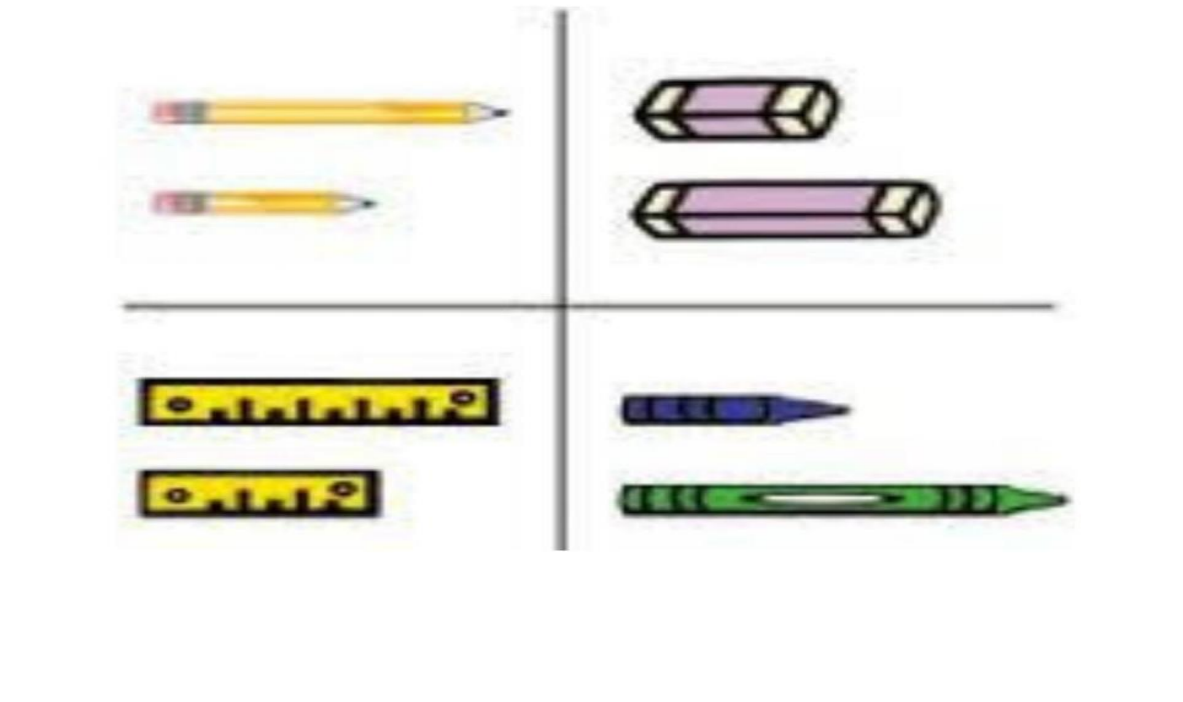